Name:…… Class:…… Date:……

Join our friend Jubilant Jellyfish to count and tick the correct number.

Tick the group, which has 4 Fishes.

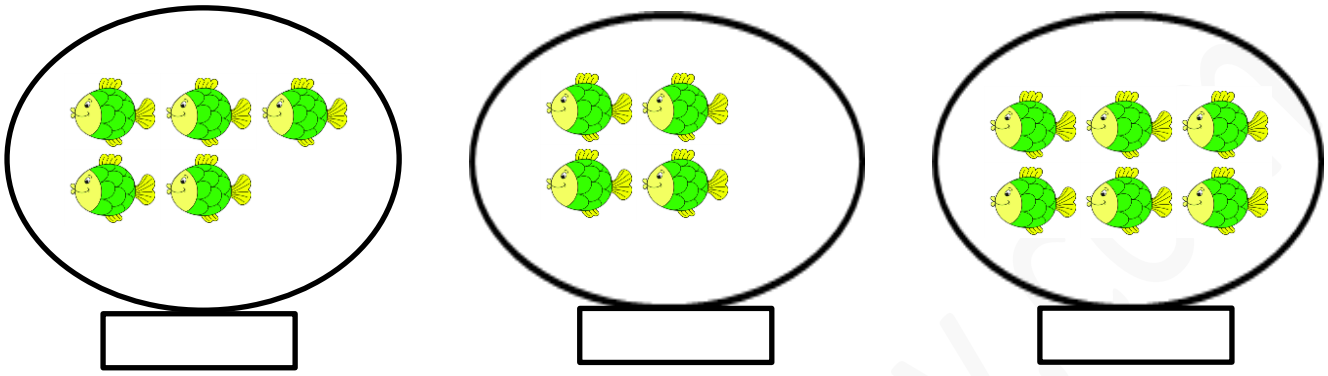

Tick the group, which has 2 Tigers.

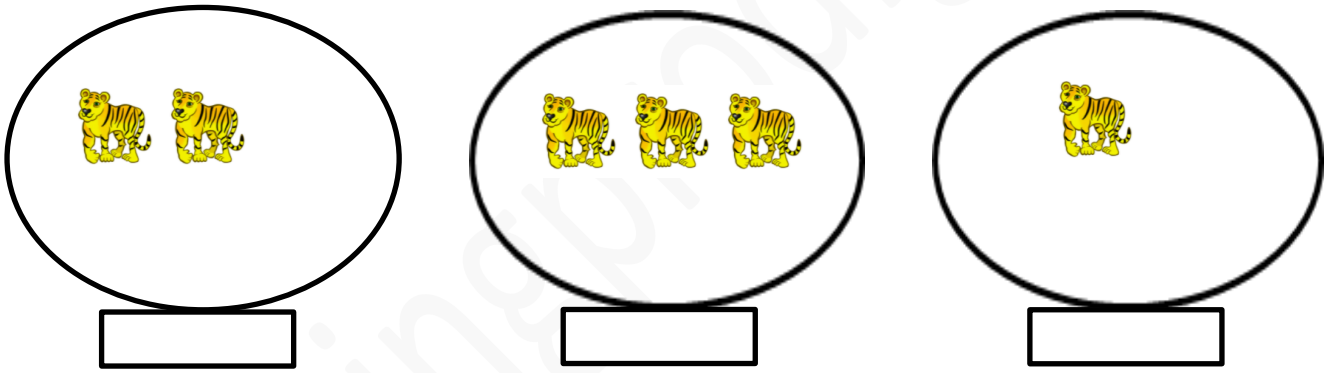

Tick the group, which has 5 Elephants.

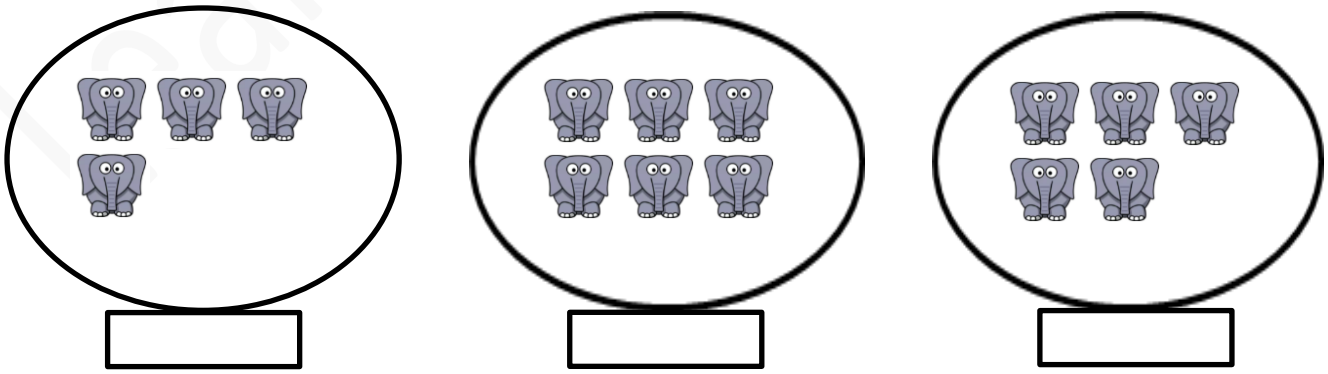

Thank you for joining me Happy Learning